Name:_____

Time and Money Practice

1.

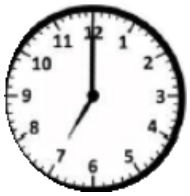

Bob eats breakfast at the time on the clock.

What time is it?

A. 12:00

B. 7:12

C. 7:00

D. 7:30

2.

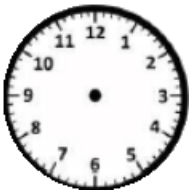

Ted arrives at practice 40 minutes after 3.
Draw the clock hands to show 40 minutes after 3.

3.

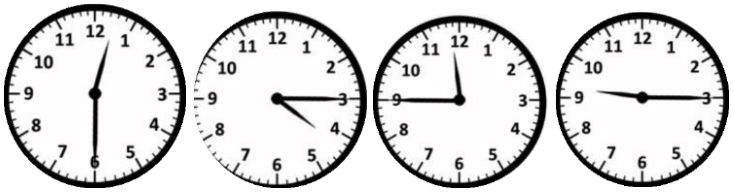

Which clock shows quarter past 9?

A B C D

4.

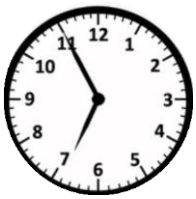

Write the time on the clock.

_____ : _____

5.

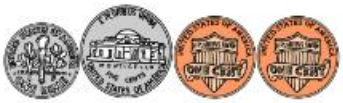

Count on. What is the total value of these coins?

   A. 37¢
   B. 17¢
   C. 4¢
   D. 32¢

= ____ ¢

6. Select **all** of the groups of coins with a total of 85¢.

- ○ 1 quarter, 4 dimes, 3 nickels and 5 pennies.
- ○ 7 dimes, 1 nickel, and 5 pennies.
- ○ 8 dimes and 5 pennies.
- ○ 10 dimes and 25 pennies.

7. Dan has some money in his pocket. Then he gets $12 for do his chores. Now he has $35. How much money did Dan have to begin with? Draw a picture or show how you solved.

_____

8.

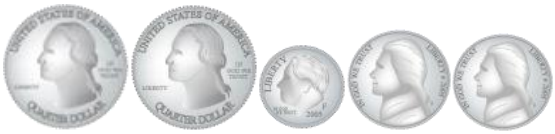

Ann gave Beth these coins. Ann says she gave Beth $1.00. Is Ann correct? Explain.

_____
_____
_____
_____

9.

Ed has

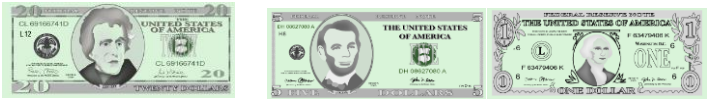

Todd has

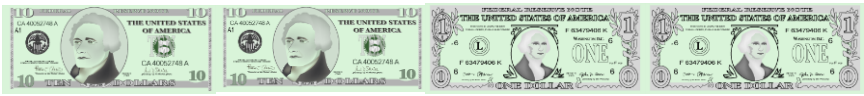

Who has more money? How much more?

_____

_____

_____

10. Match the values in column A with the equal values in column B.

Column A

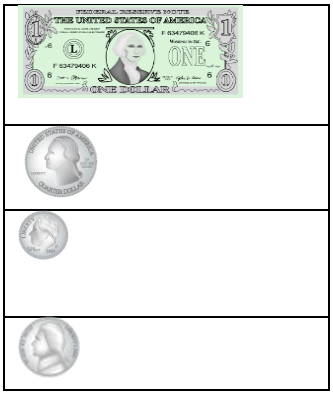

Column B

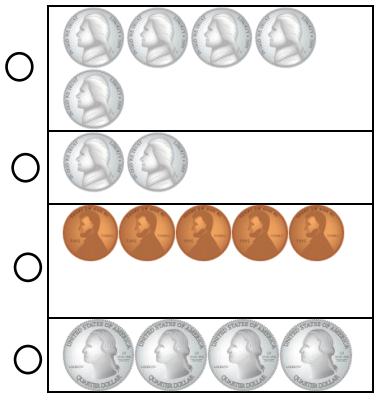